Sorting Objects Worksheet

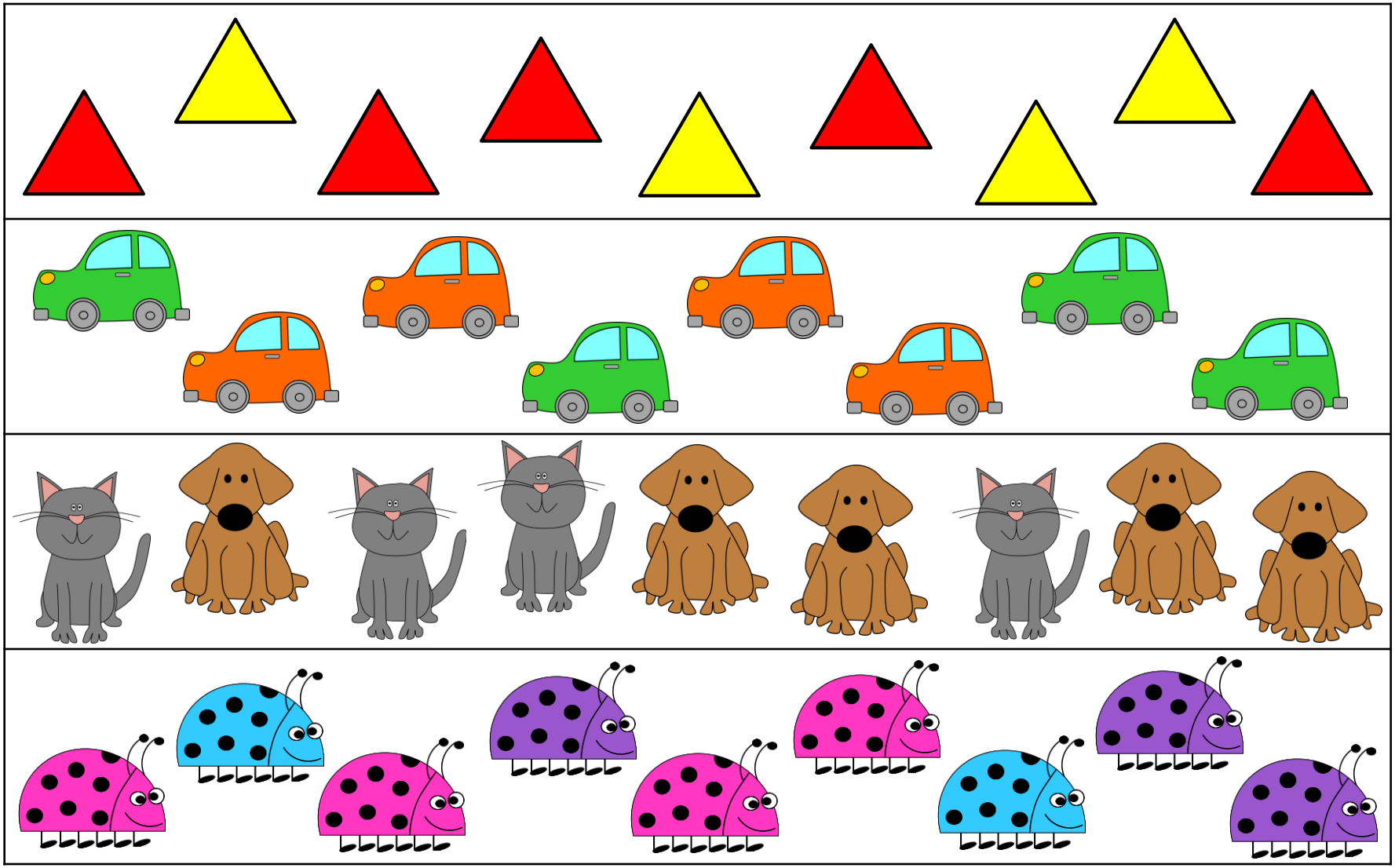

Sort the objects below into groups. Explain how you have sorted them.

Copyright 2019 Online Teaching Resources Ltd

Sorting Objects Worksheet 2

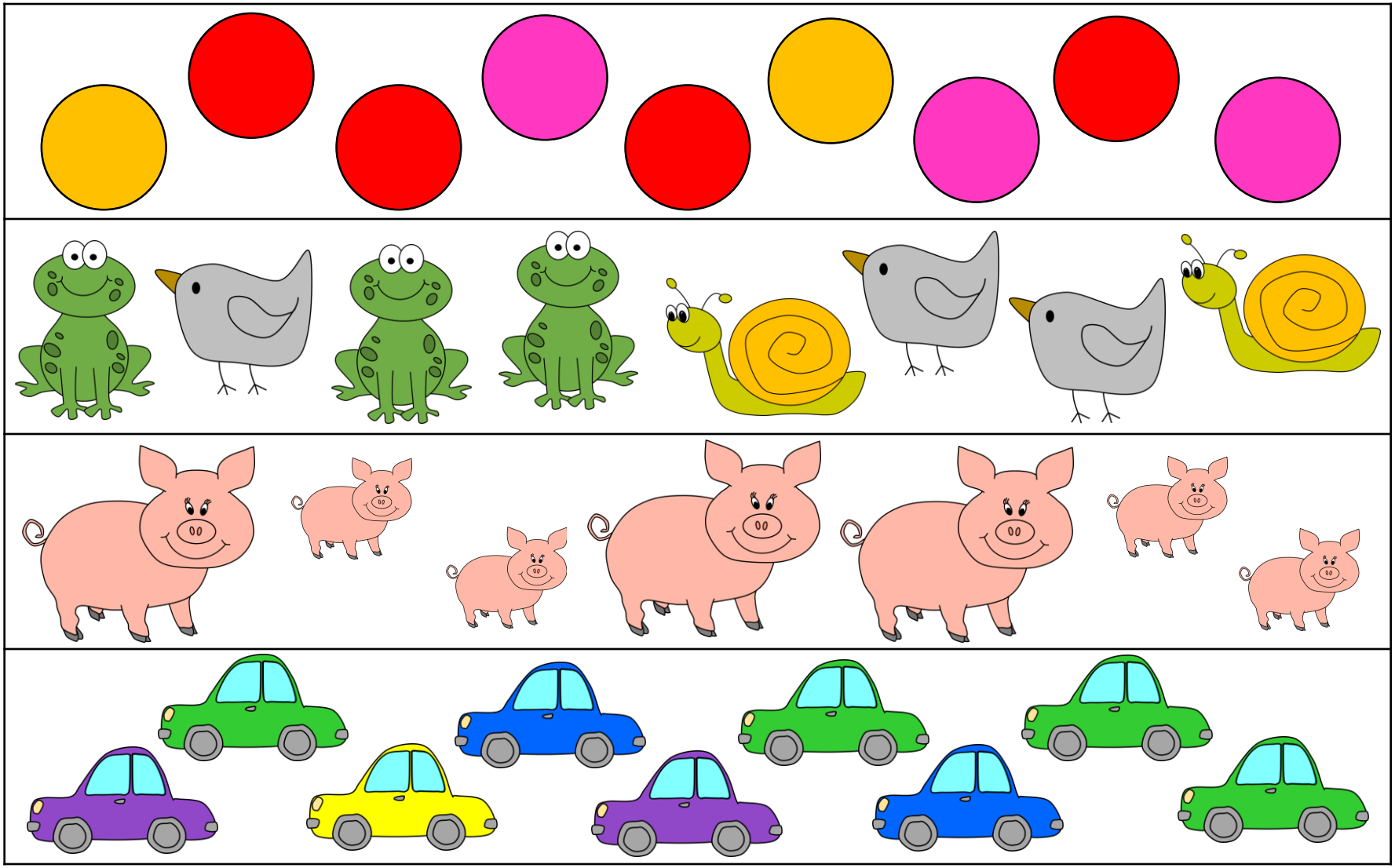

Sort the objects below into groups. Explain how you have sorted them.

Copyright 2019 Online Teaching Resources Ltd

Sorting Objects Worksheet 3

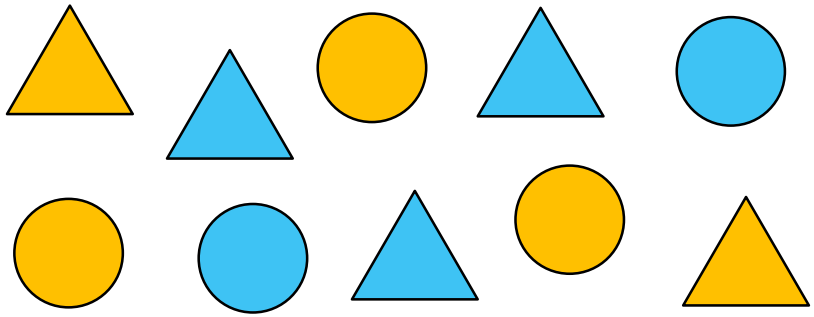

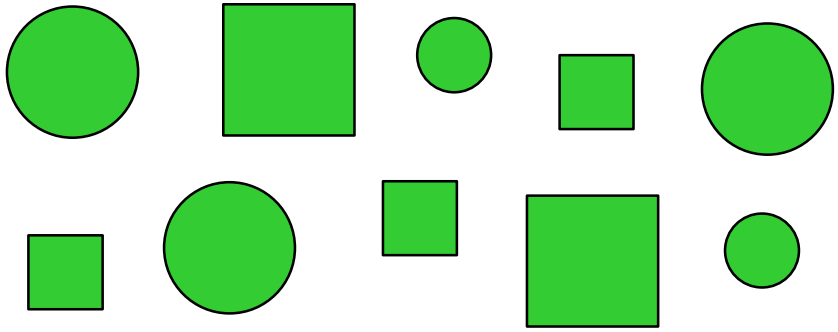

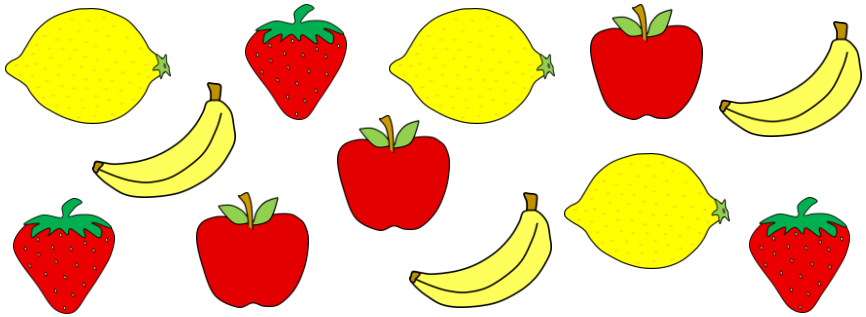

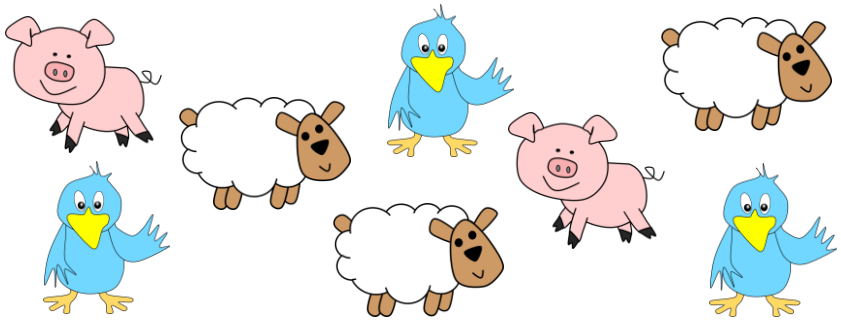

How many ways can the objects below be sorted?

Copyright 2019 Online Teaching Resources Ltd

Sorting Objects Worksheet 4

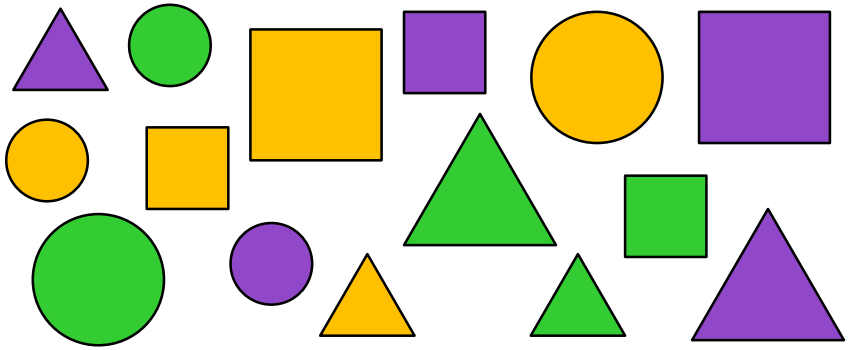

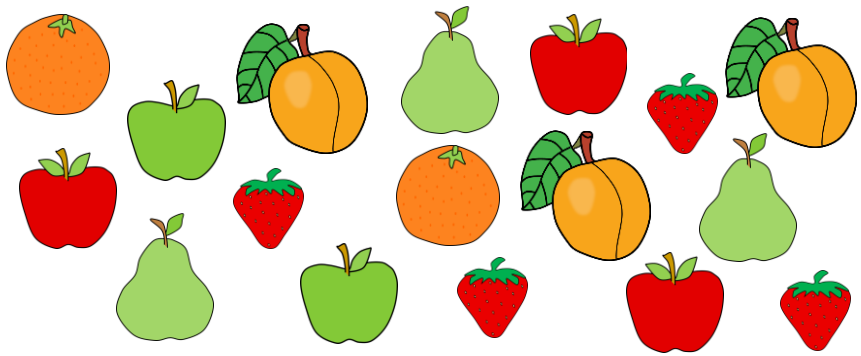

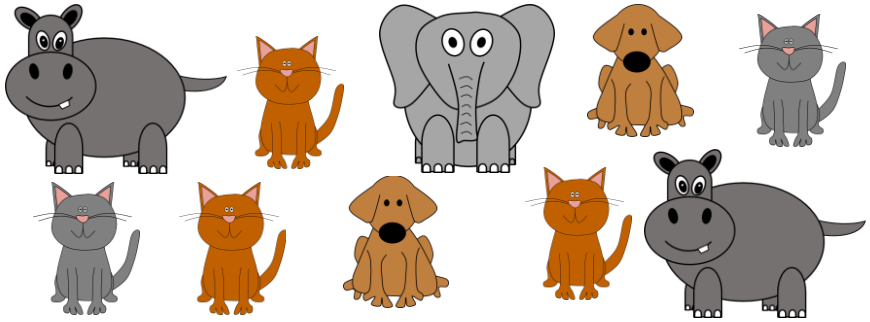

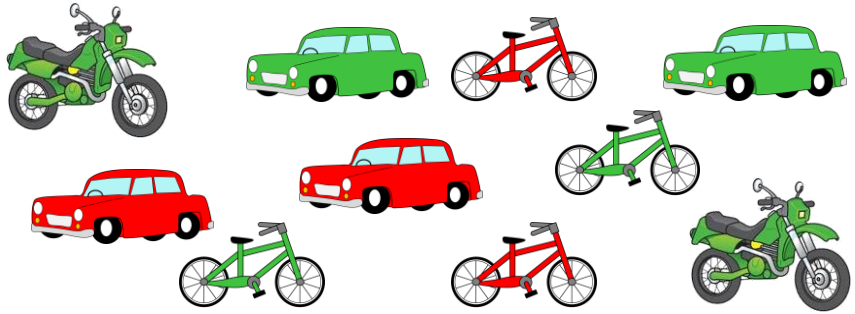

How many ways can the objects below be sorted?

Copyright 2019 Online Teaching Resources Ltd

Sorting Objects Worksheet 5

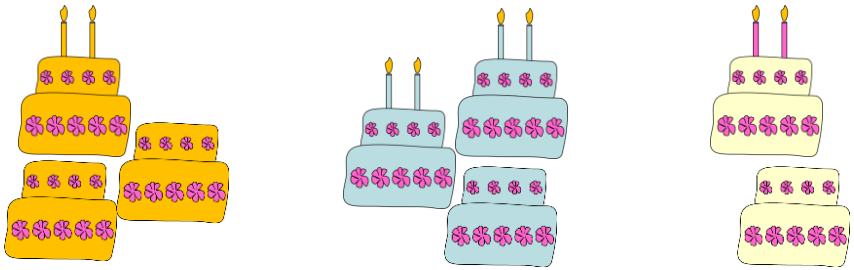

How have the cakes below been grouped? Are there other ways you could group them?

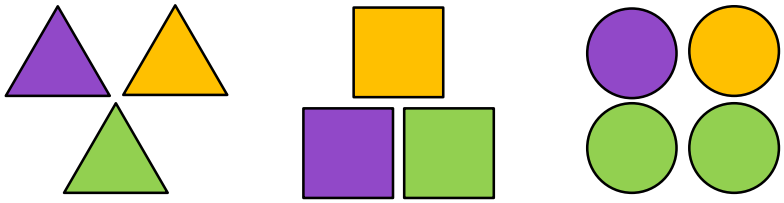

How have the shapes below been grouped? Are there other ways you could group them?

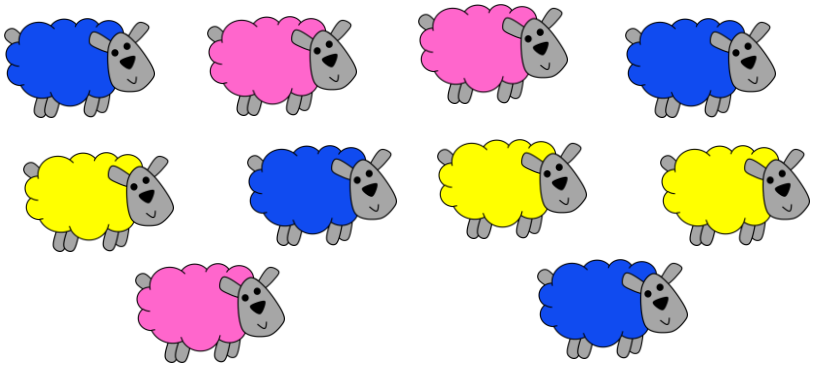

The sheep below can be sorted into 3 colour groups. Is this **true** or **false**? Explain your answer.

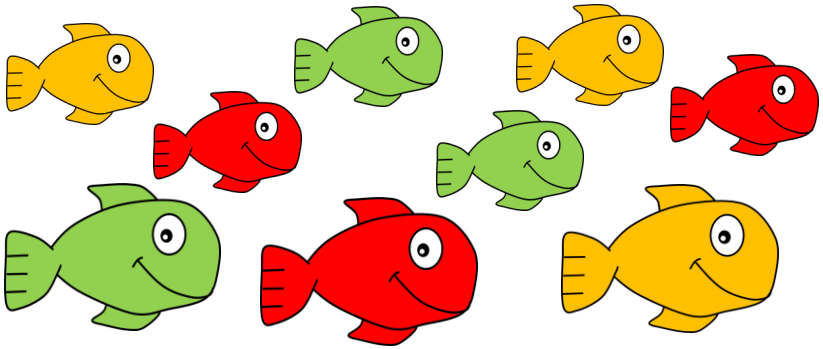

The fish below can be sorted into 2 colour groups and 3 size groups. Is this **true** or **false**? Explain your answer.

Copyright 2019 Online Teaching Resources Ltd

Sorting Objects Worksheet 6

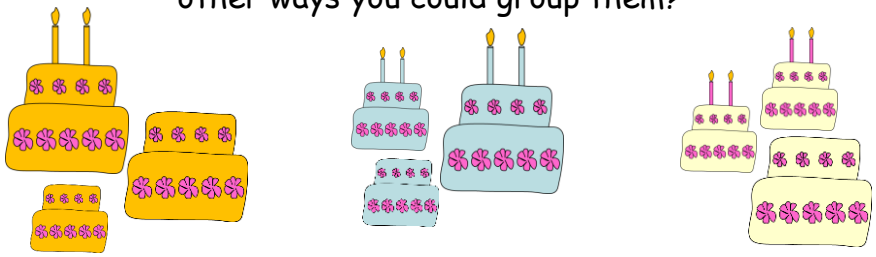

How have the cakes below been grouped? Are there other ways you could group them?

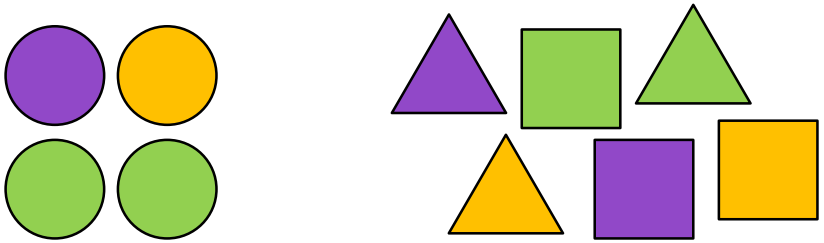

How have the shapes below been grouped? Are there other ways you could group them?

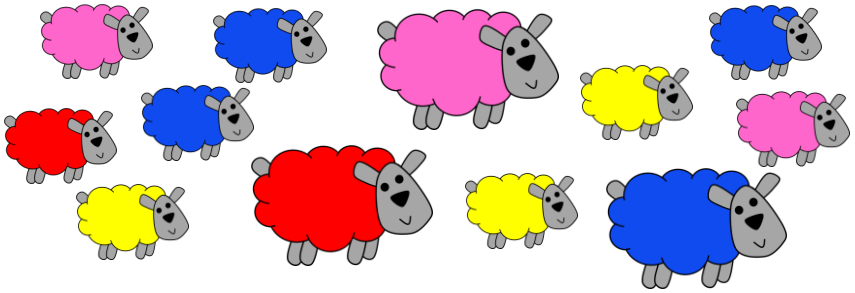

The sheep below can be sorted into 4 colour groups and 2 size groups. Is this **true** or **false**? Explain your answer.

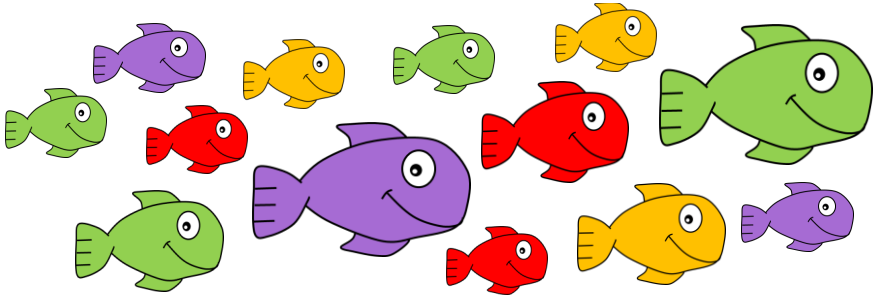

The fish below can be sorted into 2 colour groups and 3 size groups. Is this **true** or **false**? Explain your answer.

Copyright 2019 Online Teaching Resources Ltd